Thakur Educational Trust's (Regd.)

THAKUR VIDYA MANDIR HIGH SCHOOL & JR.COLLEGE

II Term Exam 2018- 2019

Subject: Geography.

Name: _____ STD: VI Div: _____ Roll No: _____

Marks: 40 Date: 05/02/ 2019 Time: 2 Hrs.

Q.1(A) Place a tick mark against correct option: **(4)**

1. Which parallels bisects the earth?

   Topic of Cancer ☐ Tropic of Capricorn ☐ Equator ☐

2. Which of the following is a two dimensional object?

   Paper ☐ Glass ☐ Pot ☐

3. In which of the following parts of Maharashtra is Granite rock found?

   Western ☐ Southern ☐ Eastern ☐

4. Which of the following products is obtained from the forest ?

   Rubber ☐ Salt ☐ Fish ☐

(B) Read the following statement and correct the wrong ones: **(4)**

1. As we move upward from sea level, the temperature of air decreases.
2. O° East median and 180° E Meridian.
3. We obtain salt from river water.
4. The water heats up and cools down slowly.

Q.2(A) Name the following: **(4)**

1. I am present in the atmosphere in the form of vapour _____.
2. I connect the places of equal temperature _____.
3. A rock formed out of volcanic froth .
4. Substance based energy resources.

(B) Answer the following in one sentences: **(4)**

1. Which device will be useful to show your village or city?
2. What are the forms of precipitation?
3. What is a rock?
4. Where does the water flowing through rivers go in the end?

Q.3(A) Answer in brief: (Any two) **(6)**

1. Write the use of minerals?
2. Write in brief about the day time in the areas between the Polar Circles and the Poles?
3. What are the causes of pollution of oceanwater?

(B) Answer in short: (any two) **(4)**

1.How is land used for various purposes?

2. Which energy sources does a man use the most? Why?

3. Write in brief about the formation process of metamorphic rocks?

Q.4(A) Give geographical reason? (Any three) **(6)**

1. The climate near the sea is cool.
2. It is necessary to conserve natural resources.
3. It is economic to carryout transport by waterways.
4. Continental areas have an extreme climate.

(B) Differentiate between: (Any two) **(4)**

1. Weather and climate.
2. Igneous Rocks and sedimentary Rocks.
3. Hydel Power and Power from Geo-thermal sources.

Q.5 Mark the following in the outline map of India:(Make Index) **(4)**

1. Maharashtra and Rajasthan.
2. Any two mineral oil fields in North-East India.
3. Any two Coal fields .
4. Godavari River Basin.

Thakur Educational Trust's (Regd.)
THAKUR VIDYA MANDIR HIGH SCHOOL & JR.COLLEGE
II TERMINAL EXAMINATION 2018- 2019
Subject: ENGLISH

Name: _____ Std: VI Div: _____ Roll No: ___
Marks: 100 Date: 08/02/2019 Time: 3hrs

Q1 Language Study:

A1 Do as Directed: (8)

i. Use different colours to highlight important features. (Change to assertive sentence) **(1)**
ii. Krakatoa is __ island in __ Sunda Strait. (Fill in the blanks with articles) **(1)**
iii. A discussion was held in the class. (Underline noun and mention its kinds) **(1)**
iv. It was an unforgettable experience. (Rewrite using adjective in the predicate, without any noun following them) **(1)**
v. Bushi and Yonamine were married in a _____ ceremony. (splendid) (Fill in the blank with the correct form of the adjective in bracket) **(1)**
vi. You wouldnt talk about wasting it. (rewrite inserting apostrophe in the correct place) **(1)**
vii. As white as _____ (Complete the following comparison)**.** **(1)**
viii. Write the antonyms of 'attractive' and 'include'. **(1)**

A2 Write the answers of the following: (8)

i. Alice sighed wearily.
(Pick out adverb and write down which verb they tell us more about) **(1)**
ii. luckily i had a few ive even peeled them for you. (Punctuate the sentence) **(1)**
iii. The next step was to decide the exact activity for their stall.(Rewrite using 'deciding') **(1)**
iv. She advised me to consult a doctor.(Underline the verb and mention whether it is Transitive or Intransitive) **(1)**
v. The lawyers had prepared their clients for the fight. (change into Future Progressive tense) **(1)**
vi. He is still ___ after he fell sick last ___.(week, weak)(Fill in the blanks using right homophones in right place) **(1)**
vii. Milo was <u>a shy young boy who lived in San Francisco</u>. (Frame Wh-questions to get underline words as the answer) **(1)**
viii. Write the meaning of the idiom 'To get into hot water'. **(1)**

Q1B Do as directed (4)

1. Children will be going to the school soon. (Change into Passive Voice) **(1)**
2. He said, "I shall give you this pen tomorrow". (Change into Indirect Speech) **(1)**
3. Use the phrase "some student representatives" in a sentence of your own. **(1)**
4. Complete the following table with present and past participle tense: **(1)**

Present	Past	Past Participle
	Froze	

Q2A Read the following passage and do the activities: (10)

A1 Complete the following sentence with the appropriate words from the extract. **(2)** i)
You will find my land between _____ .
ii) The land is also rich _____.

Friends! I am Assam, also known as Ahom. You will find my land between the beautiful valleys of the Brahmaputra and Barak rivers. They call me the gateway to the seven sisters.

My people are very hospitable. If you come here you can enjoy the cuisine which has its own distinctive aromas and flavours. I am known for my artistic heritage, exotic dance forms and elegant temples.

The rivers ensure that my territory is lush and fertile, with wetland, orchards, tea estate, and scenic forests and parks. Kaziranga National Park and Manas National Park are World Heritage Sites. My picturesque landscape of golden-green rice fields and landscape tea estates is awesome to behold! And you know, Assam tea is world famous!

The Brahmaputra is Assam's lifeline. The land is also rich in petroleum, natural gas, coal, limestone and other minor minerals.

My hand woven silks are exquisite, with natural colours and designs. They say our women weave fairy tales on their looms! Assam's silk fabrics 'Eri', 'Muga' and 'Pat' are the most sought after silks in the world of fashion.

I know that I am the land of fairs and festivals. The major festival of Assam is Bihu.

A2 Match the following: **(2)**

Friendly and generous towards guests	cuisine
Style of cooking	stylish and beautiful
awesome	hospitable
elegant	Very impressive

A3. Name the following. **(2)**

i) 2 National Parks of Assam : _____

ii) Any 2 Assam's silk fabric : _____

A4 i) My people are very hospitable. (Find out the parts of speech of the underline word) **(1)**

ii) They call me the gateway to the seven sisters. (Underline articles) **(1)**

A5. Would you like to visit Assam? Why? **(2)**

Q2B Read the following passage and do the activities: (10)

B1. Write whether the following statements are True or False: **(2)**

i) The medal is made of silver.

ii) The Param Vir Chakra medal was designed by Vikram Khanolkar.

iii) Savitribai loved India and took Indian citizenship.

iv) The words Param Vir Chakra are engraved in Hindi and English.

The medal itself is very simple in appearance. It is made of bronze, and is fitted with swivel mounting and has a plain purple ribbon. On the obverse, it has the Indian national emblem at the centre, surrounded by four replicas of 'Indra's Vajra'. On the reverse, the words Param Vir Chakra are engraved in Hindi and English, with two lotus flowers in between.

The Param Vir Chakra medal was designed by Savitribai Khanolkar. She was a European lady, who married Vikram Khanolkar, an Indian Army Officer. Savitribai loved India and took Indian citizenship. She spoke Marathi, Sanskrit, Hindi fluently and studied Indian arts and traditions in depth.

B2. What is seen on the obverse and reverse of the PVC? **(2)**

B3 i) Write the meaning of the word 'engraved'. **(1)**

ii) Write the antonym of the word 'married'. **(1)**

B4 i) Savitribai loved India and took Indian citizenship.

(Frame Wh-questions to get underline word as the answer) **(1)**

ii) The medal itself is very simple in appearance. (Identify the tense of this sentence) **(1)**

B5. What qualities, do you think, are needed to join the army/navy/air force? **(2)**

Q3A Read the following and extract do the activities: (5)

A1. Complete the following lines: **(2)**

i) Like restive horses _____.

ii) One I saw dancing excitedly _____.

Hand in hand they dance in a row,
Hither and thither, and to and fro,
Flip! Flip! Flip! And away they go-
Flutt'ring creatures as white as snow,

Like restive horses they caper and prance;
Like fairy-tale witches they wildly dance;
Rounded in front, but hollow behind,
They shiver and skip in the merry March wind.

One I saw dancing excitedly,
Struggling so wildly till she was free,
Then, leaving pegs and clothesline behind her,
She flew like a bird, and no one can find her.

A2. Write the meaning of the word 'caper' and 'restive' **(1)**

A3. What do fairy-tale witches do? **(1)**

A4. Pick out the rhyming words from the first and the second stanza of the poem. **(1)**

Q3B Read the poem and write an appreciation on the basis of the following points: (10)

* Title *Poet *Rhyme Scheme *Favourite line/lines *Figure of Speech *Theme *Why do you like the poem

Sleep, Sleep , my treasure,
The long day's pleasure
Has tired the birds, to their nests they creep;
The garden still is
Alight with lilies,
But all the daisies are fast a sleep

Sleep, Sleep, my darling,
Dawn wakes the starling,
The sparrow stirs when he sees day break;
But all the meadow
Is wrapped in shadow,
And u must sleep till the daisies wake!

Q4A Read the following passage carefully and do the activities: (10)

A1. Fill in the blanks with appropriate words from the extract. **(2)**

i. Taj Mahal of India is the _____ of love.

ii. It was got constructed by mughal emperor _____.

iii. It is the love behind this _____monument that has given a life to this monument.

iv. Taj Mahal means "_____".

Taj Mahal of India - "the epitome of love", "a monument of immeasurable beauty". The beauty of this magnificent monument is such that it is beyond the scope of words. The thoughts that come into the mind while watching the Taj Mahal of Agra is not just its phenomenal beauty, but the immense love which was the reason behind its construction. Mughal Emperor Shah Jahan got this monument constructed in the memory of his beloved wife Mumtaz Mahal, with whom he fell in love at the first sight. Ironically, the very first sight of the Taj Mahal, the epitome of love and romance, also leaves visitors mesmerized and perpetually enthralled. Standing majestically on the banks of River Yamuna, the Taj Mahal is synonymous to love and romance. It is believed that the name "Taj Mahal" was derived from the name of Shah Jahan's wife, Mumtaz Mahal and means "Crown Palace". The purity of the white marble, the exquisite ornamentation, precious gemstones used and its picturesque location, all make a visit to the Taj Mahal gain a place amongst the most sought-after tours in the world. However, until you know the love story behind the construction of the Taj Mahal, the beauty of the same would not enliven in your heart and mind and instead would come up as just another beautiful building or monument. It is the love behind this outstanding monument that has given a life to this monument.

A2i) What mesmerizes the audience? **(1)**

ii) What is Taj Mahal synonymous to? **(1)**

A3i) Give words from the passage having the same meaning as- 1) Personification 2) Captivated **(1)**

ii) Write the noun form of the words: 1) Ironically 2) Majestically **(1)**

A4 Form the antonyms of the following: **(2)**

love	
believe	
beauty	
purity	

A5 Which historical monument you like the most? Why? **(2)**

Q4B Read the above passage (Q4A) carefully and write a précis/summary writing: (Write a title, central idea and use appropriate language) (5)

Q5A Letter-Writing (Informal/Formal)

A1. You have lost an item of value on train. Write a letter to the Railway Station Master describing the item, where you left and other necessary details. **(5)**

OR

A2. Write a letter to your friend, describing about the importance of yoga.

Q5B Dialogue Writing / Interview Writing

B1. Write a dialogue between you and your friend about your special interest and the careers you wish to choose. **(5)**

OR

B2. You are going to meet a Great Indian Cricketer very soon. Prepare at least ten questions to interview him.

Q6A

A1. Information Transfer (Non-Verbal to Verbal) (5)

Read the following paragraph and make a Fact file on the basis of information provided.

Thane city is an important city in Maharashtra, adjacent to Mumbai. It is famous for the Thane fort, which is well worth a visit. It also has many historical churches. Thane has an abundance of lakes- 23 in all, including the beautiful Masunda Talao, popularly known as Talao Pali. The scenic Yeoor Hills, situated just behind the Sanjay Gandhi National Park, are to be found in Thane. Two rivers, the Ulhas and the Vaitarna flow through Thane district. The major festivals celebrated in Thane city are Ganesh Chathurthi, Navratri, Diwali and Gudi Padva. From November to March, the climate is pleasant and this is the best time to visit the city. Originally, Thane city was known as Shristhanaka, which means 'the residence of Lord Ganesha'. Today, it is often called the 'City of lakes'.

OR

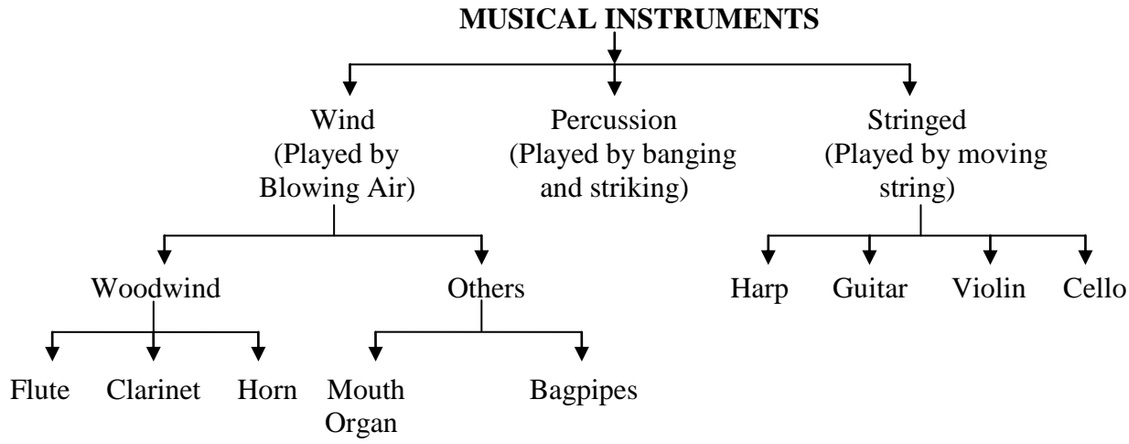

A2. **Information Transfer (Verbal to Non-Verbal)**

Study the following tree diagram and write a paragraph on it.

Q6B Report Writing:

B1. You are a reporter of The Times of India. You were asked to cover an inauguration of an exhibition on vital social issue. Mentioning all relevant details write a report. **(5)**

OR

B2. A Blood Donation Camp was organized by your school last week. Write a report of the same for your school magazine.

Q7A Expand any one of the given two ideas: **(5)**

i) Do not count the chickens before they are hatched.

ii) Make hay while the sun shines.

Q7B Answer Any one of the following:

B1. Develop a story, with the following beginning. Also give a suitable title: **(5)**

"I was alone at home. Suddenly the phone rang….."

OR

B2. The role of teachers in everyone's life is great as they are the only visual source of knowledge for their students. Prepare a speech on the Role of Teacher, for you school morning assembly.

*******ALL THE BEST*******

Thakur Educational Trust's (Regd)

THAKUR VIDYA MANDIR HIGH SCHOOL & JR.COLLEGE

II TERMINAL EXAMINATION 2018- 2019

Subject: ENGLISH

Name: _____ Std: VI Div: _____ Roll No: ___

Marks: 100 Date: 08/02/2019 Time: 3hrs

Q1 Language Study:

A1 Do as Directed: (8)

ix. Use different colours to highlight important features. (Change to assertive sentence) **(1)**

x. Krakatoa is __ island in __ Sunda Strait. (Fill in the blanks with articles) **(1)**

xi. A discussion was held in the class. (Underline noun and mention its kinds) **(1)**

xii. It was an unforgettable experience. (Rewrite using adjective in the predicate, without any nouns following them) **(1)**

xiii. Bushi and Yonamine were married in a _____ ceremony. (splendid) (Fill in the blanks with the correct forms of the adjectives in bracket) **(1)**

xiv. You wouldnt talk about wasting it. (rewrite inserting apostrophe in the correct place) **(1)**

xv. As white as _____ (Complete the following comparisons)**.** **(1)**

xvi. Write the antonyms of 'attractive' and 'include'. **(1)**

A2 Write the answers of the following: (8)

viii. Alice sighed wearily.
(Pick out adverb and write down which verb they tell us more about) **(1)**

ix. luckily i had a few ive even peeled them for you. (Punctuate the sentence) **(1)**

x. The next step was to decide the exact activity for their stall.(Rewrite using 'deciding') **(1)**

xi. She advised me to consult a doctor.(Underline the verb and mention whether it is Transitive or Intransitive) **(1)**

xii. The lawyers had prepared their clients for the fight. (change into Future Progressive tense) **(1)**

xiii. He is still ___ after he fell sick last ___.(week, weak)(Fill in the blank using right homophone in right place) **(1)**

xiv. Milo was <u>a shy young boy who lived in San Francisco</u>. (Frame Wh-questions to get underline words as the answer) **(1)**

viii. Write the meaning of the idiom 'To get into hot water'. **(1)**

Q1B Do as directed (4)

5. Children will be going to the school soon. (Change into Passive Voice) **(1)**
6. He said, "I shall give you this pen tomorrow". (Change into Indirect Speech) **(1)**
7. Use the phrase "some student representatives" in a sentence of your own. **(1)**
8. Complete the following table with present and past participle tense:

Present	Past	Past Participle
	Froze	

Q2A Read the following passage and do the activities: (10)

A1 Complete the following sentence with the appropriate words from the extract. **(2)**

i) You will find my land between _____ .

ii) The land is also rich _____.

Friends! I am Assam, also known as Ahom. You will find my land between the beautiful valleys of the Brahmaputra and Barak rivers. They call me the gateway to the seven sisters.

My people are very hospitable. If you come here you can enjoy the cuisine which has its own distinctive aromas and flavours. I am known for my artistic heritage, exotic dance forms and elegant temples.

The rivers ensure that my territory is lush and fertile, with wetland, orchards, tea estate, and scenic forests and parks. Kaziranga National Park and Manas National Park are World Heritage Sites. My picturesque landscape of golden-green rice fields and landscape tea estates is awesome to behold! And you know, Assam tea is world famous!

The Brahmaputra is Assam's lifeline. The land is also rich in petroleum, natural gas, coal, limestone and other minor minerals.

My hand woven silks are exquisite, with natural colours and designs. They say our women weave fairy tales on their looms! Assam's silk fabrics 'Eri', 'Muga' and 'Pat' are the most sought after silks in the world of fashion.

I know that I am the land of fairs and festivals. The major festival of Assam is Bihu.

A2 Match the following: (2)

Friendly and generous towards guests	cuisine
Style of cooking	stylish and beautiful
awesome	hospitable
elegant	Very impressive

A3. Name the following. **(2)**

iii) 2 National Parks of Assam : _____

iv) Any 2 Assam's silk fabric : _____

A4 i) My people are very <u>hospitable</u>. (Find out the parts of speech of the underline word) **(1)**

ii) They call me the gateway to the seven sisters.
(Underline articles) **(1)**
A5. Would you like to visit Assam? Why? **(2)**

Q2B Read the following passage and do the activities: (10)

B1. Write whether the following statements are True or False: **(2)**
ii) The medal is made of silver.
ii) The Param Vir Chakra medal was designed by Vikram Khanolkar.
iii) Savitribai loved India and took Indian citizenship.
iv) The words Param Vir Chakra are engraved in Hindi and English.

The medal itself is very simple in appearance. It is made of bronze, and is fitted with swivel mounting and has a plain purple ribbon. On the obverse, it has the Indian national emblem at the centre, surrounded by four replicas of 'Indra's Vajra'. On the reverse, the words Param Vir Chakra are engraved in Hindi and English, with two lotus flowers in between.

The Param Vir Chakra medal was designed by Savitribai Khanolkar. She was a European lady, who married Vikram Khanolkar, an Indian Army Officer. Savitribai loved India and took Indian citizenship. She spoke Marathi, Sanskrit, Hindi fluently and studied Indian arts and traditions in depth.

B2. What is seen on the obverse and reverse of the PVC? **(2)**
B3 i) Write the meaning of the word 'engraved'. **(1)**
ii) Write the antonym of the word 'married'. **(1)**
B4 i) Savitribai loved <u>India</u> and took Indian citizenship.
(Frame Wh-questions to get underline word as the answer) **(1)**
ii) The medal itself is very simple in appearance. (Identify the tense of this sentence) **(1)**
B5. What qualities, do you think, are needed to join the army/navy/air force? **(2)**

Q3A Read the following and extract do the activities: (5)

A1. Complete the following lines: (2)
iii) Like restive horses _____.
iv) One I saw dancing excitedly _____.

Hand in hand they dance in a row,
Hither and thither, and to and fro,
Flip! Flip! Flip! And away they go-
Flutt'ring creatures as white as snow,

Like restive horses they caper and prance;
Like fairy-tale witches they wildly dance;
Rounded in front, but hollow behind,
They shiver and skip in the merry March wind.

One I saw dancing excitedly,
Struggling so wildly till she was free,
Then, leaving pegs and clothesline behind her,
She flew like a bird, and no one can find her.

A3. Write the meaning of the word 'caper' and 'restive' **(1)**
A3. What do fairy-tale witches do? **(1)**
A4. Pick out the rhyming words from the first and the second stanza of the poem. **(1)**

Q3B Read the poem and write an appreciation on the basis of the following points: (10)

* Title *Poet *Rhyme Scheme *Favourite line/lines *Figure of Speech *Theme *Why do you like the poem

If I can stop one heart from breaking,
I shall not live in vain;
If I can ease one life the aching,
Or cool one pain,
Or help one fainting robin
Unto his nest again,
I shall not live in vain.

Q4A Read the following passage carefully and do the activities: (10)

A1. Fill in the blanks with appropriate words from the extract. (2)
i. Taj Mahal of India is the _____ of love.
ii. It was got constructed by mughal emperor _____.
iii. The rich beauty of this visual _____ turns visceral on knowing the reason behind its construction.
iv. Taj Mahal means "_____".

Taj Mahal of India - "the epitome of love", "a monument of immeasurable beauty". The beauty of this magnificent monument is such that it is beyond the scope of words. The thoughts that come into the mind while watching the Taj Mahal of Agra is not just its phenomenal beauty, but the immense love which was the reason behind its construction. Mughal Emperor Shah Jahan got this monument constructed in the memory of his beloved wife Mumtaz Mahal, with whom he fell in love at the first sight. Ironically, the very first sight of the Taj Mahal, the epitome of love and romance, also leaves visitors mesmerized and perpetually enthralled.

Standing majestically on the banks of River Yamuna, the Taj Mahal is synonymous to love and romance. It is believed that the name "Taj Mahal" was derived from the name of Shah Jahan's wife, Mumtaz Mahal and means "Crown Palace". The purity of the white marble, the exquisite ornamentation, precious gemstones used and its picturesque location, all make a visit to the Taj Mahal gain a place amongst the most sought-after tours in the world. However, until you know the love story behind the construction of the Taj Mahal, the beauty of the same would not enliven in your heart and mind and instead would come up as just another beautiful building or monument. It is the love behind this outstanding monument that has given a life to this monument.

A2i) What mesmerizes the audience? **(1)**

ii) What is Taj Mahal synonymous to? **(1)**

A3i) Give words from the passage having the same meaning as- 1) Personification 2) Captivated **(1)**

ii) Write the noun form of the words: 1) Ironically 2) Majestically **(1)**

A4 Form the antonyms of the following: **(2)**

love	
believe	
beauty	
purity	

A5 Which historical monument you like the most? Why? **(2)**

Q4B Read the above passage (Q4A) carefully and write a précis/summary writing: (Write a title, central idea and use appropriate language) (5)

Q5A Letter-Writing (Informal/Formal)

A1. You have lost an item of value on train. Write a letter to the Railway Station Master describing the item, where you left and other necessary details. **(5)**

OR

A2. Write a letter to your friend, describing about the importance of yoga.

Q5B Dialogue Writing / Interview Writing

B1. Write a dialogue between you and your friend about your special interest and the careers you wish to choose. **(5)**

OR

B2. You are going to meet a Great Indian Cricketer very soon. Prepare at least ten questions to interview him.

Q6A

A1. Information Transfer (Non-Verbal to Verbal) (5)

Read the following paragraph and make a Fact file on the basis of information provided.

Thane city is an important city in Maharashtra, adjacent to Mumbai. It is famous for the Thane fort, which is well worth a visit. It also has many historical churches. Thane has an abundance of lakes- 23 in all, including the beautiful Masunda Talao, popularly known as Talao Pali. The scenic Yeoor Hills, situated just behind the Sanjay Gandhi National Park, are to be found in Thane. Two rivers, the Ulhas and the Vaitarna flow through Thane district. The major festivals celebrated in Thane city are Ganesh Chathurthi, Navratri, Diwali and Gudi Padva. From November to March, the climate is pleasant and this is the best time to visit the city. Originally, Thane city was known as Shristhanaka, which means ‘the residence of Lord Ganesha’. Today, it is often called the ‘City of lakes’.

OR

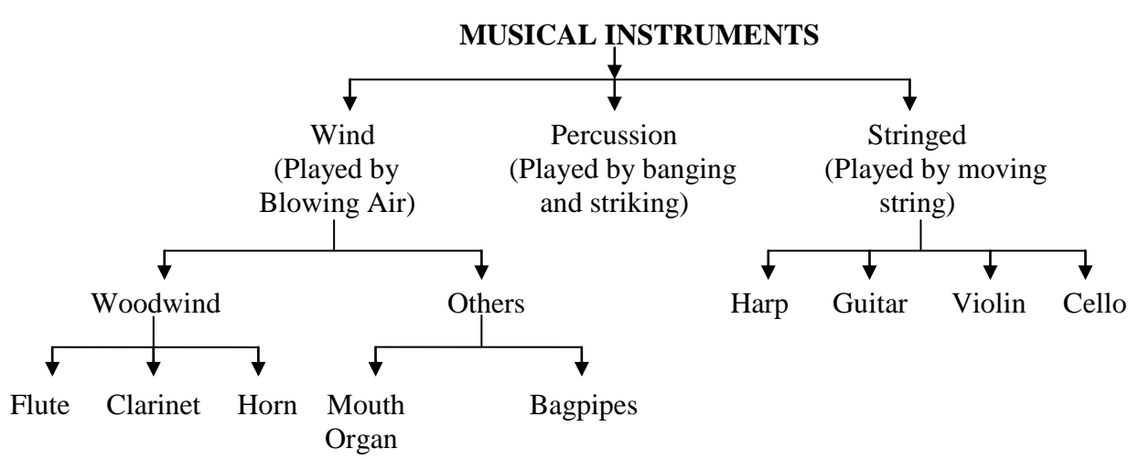

A2. **Information Transfer (Verbal to Non-Verbal)**

Study the following tree diagram and write a paragraph on it.

Q6B Report Writing:

B1. You are a reporter of a national daily. You were asked to cover an inauguration of an exhibition on vital social issue. Mentioning all relevant details write a report. **(5)**

OR

B2. A Blood Donation Camp was organized by your school last week. Write a report of the same for your school magazine.

Q7A Expand any one of the given two ideas: **(5)**

i) Do not count the chickens before they are hatched.

ii) Make hay while the sun shines.

Q7B Answer Any one of the following:

B1. Develop a story, with the following beginning. Also give a suitable title: **(5)**

"I was alone at home. Suddenly the phone rang….."

OK

B2. The role of teachers in everyone's life is great as they are the only visual source of knowledge for their students. Prepare a speech on the Role of Teacher, for you school morning assembly.

*******ALL THE BEST*******

Thakur Educational Trust's (Regd.)

THAKUR VIDYA MANDIR HIGH SCHOOL & JR.COLLEGE

II-TERMINAL RE-EXAMINATION 2018- 2019

Subject: Science.

Name: _____ STD: VI Div: _____ Roll No: _____

Marks: 80 Date: 27/02/2019 Time: 2hr 45 mins.

Science I

Q1 (A) Complete the following activity

a) Fill in the blanks **(2)**

1) The property of solid to regain shape and size is called _____.
2) A meteor falling from the sky is _____.

b) Odd one out -- Load ,Fulcrum ,Effort ,Machine **(1)**

c)State true or false.If it is false rewrite correct sentence. **(2)**

1) Winnowing food grains is an example of frictional force .
2) Solid carbondioxide is called dry ice .

(B)) Choose the correct alternative and rewrite sentence . **(5)**

1) The property of solid to change into liquid is called _____.
   a) melting b)boiling c) freezing d) condensation
2) Speed is the ratio of _____ to time .
   a) distance b) velocity c) displacement d) acceleration
3)The structure of a simple machine is _____ ..
   a)easy b) simple c) complicated d) different
4) _____ is not a natural source of light .
   a)star b)candle c) moon d) sun
5) The image obtained in pinhole camera is _____.
   a) erect b) inverted c) straight d)luminous

Q2 Answer the following questions (any five) **(10)**

1) Explain periodic motion .
2) What do you mean by boiling ?
3) Explain Archimedes screw .
4) Explain how sound propagates through solids .
5) What is Newton disc .explain it .
6) How is image formed on screen ?
7) Why should we maximize the use of non-conventional energy resources ?

Q3 Answer the following questions (any five) **(15)**

1) Why should we save energy ?
2) What should we do when factory is producing continuous loud sound
3) Which measures are taken to control noise pollution ?
4) Explain Lateral Inversion .
5) Describe natural chain of transformation of energy .
6) What is meant by complex machines ?
7) When can an object be seen ?

Q4 Attempt any one of the following **(5)**

1) Explain Reflection of light with diagram .
2) Write note on characteristics of substances in detail.

Science II

Q5 Complete the following activity .

a) Fill in the blanks **(2)**

1) Dodder is a_____ plant .
2) _____ is useful for blood clotting .

b) Find the odd one out; **(1)**

1)grapes ,oranges ,lemon ,hibiscus

c) state true or false .if its false rewrite correct sentence . **(2)**

1) Forest fire can cause air pollution .
2) Honeybee is an aerial insect .

B) Choose the correct alternative and rewrite correct sentence. **(5)**

1) Pulses are good sources of _____.
a) cabohydrates b) protein c) fats d) minerals
2) Rubber made by vulcanization is _____ material.
a) natural b) artificial c) soft d) very soft
3) _____ is a process by which plants make their own food .
a) excretion b) digestion c) assimilation d) photosynthesis
4) _____ can cause disruption of electric supply.
a) storm b) flood c) earthquake d) forest fire
5) Rayon is also known as _____.
a) silk b) nylon c) terylene d) dacron

Q 6 Answer the following questions (any five) (10)
1)What are junk food .What happens if we take excess of junk food ?
2)Distinguish between vertebrates and invertebrates .
3)Write a note on Herbs .
4)Which task can be done by using a lever ?
5)Write causes of storm ..
6)How are paper manufactured ?
7)Give Reason : The stem of cactus is fleshy .

Q (7) Answer the following questions .(Any five) (15)
1)Write note on Malnutrition .
2)Write a note on vulcanization .
3) What are different criteria are used to classify plants ?
4) Give Reason : Humus is a natural material .
5) How is terylene prepared ?
6) How is pearl obtained ?
7) Write significance of balanced diet .

Q8)Attempt the following : (Any one) (5)
1) What are fibres ? Explain advantages of synthetic fibres .
2) What are different criteria used to classify plants ?

ALL THE BEST

Thakur Educational Trust's (Regd.)

THAKUR VIDYA MANDIR HIGH SCHOOL & JR.COLLEGE

II-TERMINAL EXAMINATION 2018- 2019

Subject: Science.

Name: _____ STD: VI Div: _____ Roll No: _____

Marks: 80 Date: 11/02/2019 Time: 2hr 45 mins.

Science I

Q1 (A) Complete the following activity

b) Fill in the blanks

(2)

3) The property of resisting other substances is called _____.

4) A meteor falling from the sky is _____.

b) Odd one out -- Load ,Fulcrum ,Effort ,Machine **(1)**

c)State true or false .If it is false rewrite correct sentence.

(2)

3) Winnowing food grains is an example of muscular force .

4) Solid carbondioxide is called dry ice .

(B)) Choose the correct alternative and rewrite sentence .

(5)

1) The property of solid to change into liquid is called _____.

a) melting b)boiling c) freezing d) condensation

2) Speed is the ratio of _____ to time .

a) distance b) velocity c) displacement d) acceleration

3)The structure of a complex machine is _____ .

a)easy b) simple c) complicated d) different

4) _____ is an artificial source of light .

a)star b)candle c) moon d) sun

5) The image obtained in pinhole camera is _____.

a) erect b) inverted c) straight d)luminous

Q2 Answer the following questions (any five)

(10)

8) Explain circular motion .

9) What do you mean by melting ?

10) Explain Archimedes screw .

11) Explain how sound propagates through solids .

12) What is Newton disc .explain it .

13) How shadow is formed ?

14) Why should we maximize the use of non-conventional energy resources ?

Q3 Answer the following questions (any five) **(15**

)

8) Why should we save energy ?

9) What should we do when factory is producing continuous loud sound

10) Which measures are taken to control noise pollution ?

11) Describe type of image seen in the mirror .

12) Describe natural chain of transformation of energy .

13) What is meant by complex machines ?

14) How do we come to know that light travels in straight line path ?

Q4 Attempt any one of the following

(5)

3) Explain Reflection of light with diagram .

4) Write note on characteristics of metals in detail.

Science II

Q5 Complete the following activity .

c) Fill in the blanks

(2)

3) Climbers have _____ roots .

4) _____ is useful for blood clotting .

d) Find the odd one out;

(1)

1)grapes ,oranges ,lemon ,hibiscus

c) state true or false .if its false rewrite correct sentence . (2)

1) There is need for disaster management .

2) Honeybee is an aerial insect .

B) Choose the correct alternative and rewrite correct sentence. (5)

1) Pulses are good sources of _____.

a) cabohydrates b) protein c) fats d) minerals

2) Rubber made by vulcanization is _____ material.

a) natural b) artificial c) soft d) very soft

3) _____ is a process by which plants make their own food .

a) excretion b) digestion c) assimilation d) photosynthesis

4) _____ can cause disruption of electric supply.

a) storm b) flood c) earthquake d) forest fire

5) Rayon is also known as _____.

a) silk b) nylon c) terylene d) dacron

Q 6 Answer the following questions (any five)

(10)

1)What are junk food .What happens if we take excess of junk food ?

2)Distinguish between vertebrates and invertebrates .

3)Write a note on creepers.

4)Which task can be done by using a lever ?

5)Write effects of floods .

6)How are fibres of terylene manufactured ?

7)Give Reason : The stem of cactus is fleshy .

Q (7) Answer the following questions .(Any five)

(15)

1)How to avoid obesity ?

2)Write a note on vulcanization .

3) What are different criteria are used to classify plants ?

4) Give Reason : Humus is a natural material .

5) How is paper manufactured ?

6) How is pearl obtained ?

7) Write significance of balanced diet .

Q8)Attempt the following : (Any one)

(5)

3) What are fibres ? Explain rayon and nylon fibres .

4) What are different criteria used to classify animals ?

ALL THE BEST

Thakur Educational Trust's (Regd.)

THAKUR VIDYA MANDIR HIGH SCHOOL &JR.COLLEGE

II Terminal Exam. 2018- 2019

Subject: History/ Civics.

Name: _____ STD: 6Div: _____ Roll No: _____

Marks: 60 Date: 09/ 02/2019 Time: 2hrs.30mins

HISTORY

Q1. A. Fill in the blanks in the given statements choosing the correct alternative from the brackets: **(4)**

1. The Harappans _____ their dead ones. (cremated, buried, preserved)
2. The definite and regular pattern followed in nature is called _____. (Sat, Rita, Om)
3. Thousands of students could live at the _____ University. (Nalanda, Takshashila, Kanchi)
4. _____ was the Capital of Pandyas. (Badami, Madhurai, Pratishthan)

Q1. B. Identify the wrong pair, correct it and rewrite: (Write the wrong pair and corrected pair only, do not write the question pairs) **(4)**

a. 1. Simuk- Satavahana
2. Vindhyashakti- Pallava
3. Dantidurg-Rashtrakuta
4. Pulakeshi I- Chalukya

b. 1. Pravarsen II- Setubandh
2. Kalidasa- Ratna Charita
3. Charaka- Charak Samhita
4. Ashvaghosh- Buddhacharita

c. 1. Gramani- Head of the village
2. Vishpati- Head of group of villages
3. Bhagdugh- Collected Taxes
4. Grihapati- Head of the town

d. 1. Shrigupta- Founder of Gupta Dynasty
2. ChandraGupta I- Foundation of Gupta Empire
3. Samudragupta- Patron of learning and art
4. Pushyavarman-Founder of Kushana kingdom

Q2. A. Complete the following concept maps. (any 2) **(4)**

1)

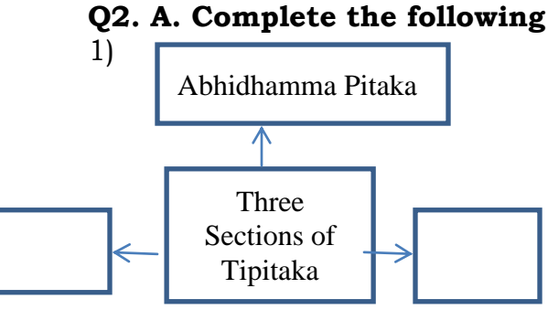

2)

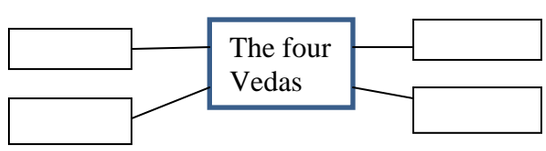

3)

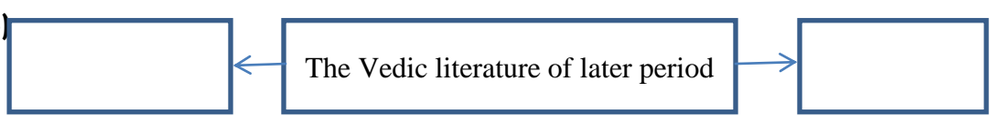

Q2. B. Write short Notes/ Explain the concept: (any 2) **(4)**

1. Gana Parishad.
2. Tri-Samudra-Toya-Peet-Vahan
3. Therigatha.

Q3. A Explain the statements with reason: (any 2) **(6)**

1. The Maurya Empire came to an end.
2. Coins of Greek kings were characteristic.
3. The iron pillar at Mehrauli is an excellent example of metallurgical skill.
4. Harshavardhan is known in the history for his munificence and concern for the welfare of his subjects.
5. Emperor Ashoka decided never to wage a war again.

Q3. B. Answer in brief. (any 2) **(6)**

1. Which themes are discussed in Ayurveda ?
2. How did Ashoka protect forests and wildlife ?

3. Write about the Agamgranthas. (3 points)

Q4. Read the passage and answer the questions based on it. (4)

At the time of the rise of the Magadha empire, Daryush, the Iranian Emperor, invaded India and conquered Gandhar and Sindh provinces. This led to the development of diplomatic and later trade relations between India and Iran. The Greek king Alexander defeated the Iranian empire and then invaded India. Alexander had to face fierce opposition from Indian kings.

1. Who invaded India at the time of the rise of the Magadha Empire and which provinces were conquered by him ?
2. India developed trade relations with which country ?
3. From whom did Alexander face fierce opposition ?

Q5. Answer the following questions in detail. (any 2) (8)

1. Explain Agamgranthas. (4 points)
2. Explain Arsha Epics. (4 points)
3. Public welfare work of king Ashoka. (4 points)

CIVICS

Q6. Fill in the blanks in the given statements choosing the correct alternative from the brackets: (4)

1. Healthy and mutual dependence is promoted by _____. (disputes, prejudices, co-operation)
2. _____ looks after the administration of the village. (Gram Panchayat, Panchayat Samiti, Zilla Parishad)
3. BDO is appointed by _____. (Panchayat Samiti, State Government; Zilla Parishad)
4. The _____ is regarded as the first citizen of the city. (Mayor, President, Commissioner)

Q7. Explain with reason whether the statements are true or false: (any 2) (4)

1. Our country has accepted the principle of Secularism.
2. It is Sarpanch's responsibility to call the meeting of Gram Sabha.
3. A member of the Municipal Corporation is called Panch.

Q8. A. Explain the concept. (any 2) (4)

1. Sarpanch. (2 points)
2. Panchayati Raj Institution.
3. Chief Executive Officer. (2 points)

Q8. B. Do as directed/ instructed.

Complete the following concept maps. (any 2) (4)

1.

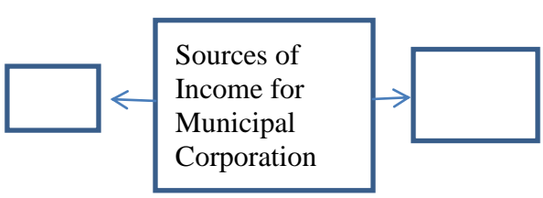

2.

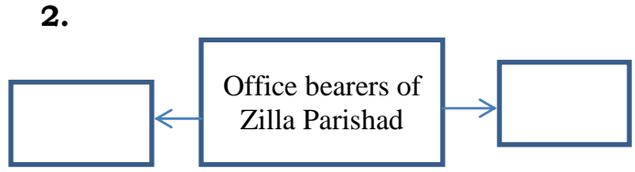

3.

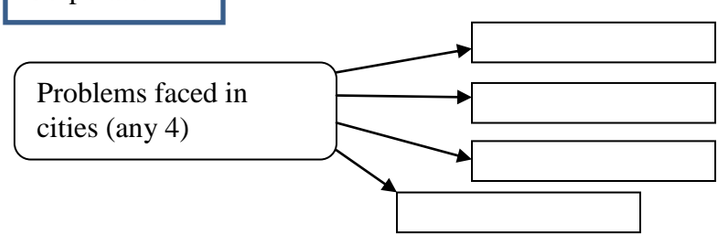

Q9. Answer the following in brief. (any 2) (4)

1. Write 2 points about participation of women in Gram Sabha.
2. Mention any 2 obligatory functions of Municipal Corporation.
3. Mention any two facilities in Cities.

BEST OF LUCK

Thakur Educational Trust's (Regd.)

THAKUR VIDYA MANDIR HIGH SCHOOL & JR.COLLEGE

II TERMINAL EXAM 2018- 2019

Subject: Maths.

Name: _____ STD: VI Div: _____ Roll No: _____

Marks: 80 Date: 4/01/2019 Time:2hr45mins

Q I A Solve any eight of the following questions **(8)**

1. Give two examples of line segment from your surroundings.
2. Name the arms of the angle LMN.
3. Write the opposite number of -64.
4. Write the reciprocal of the number 8.
5. Subtract: 290-29.6
6. What is the distance between the thinner vertical and horizontal lines on the graph paper?
7. Name the Axes of the letter H and I .
8. Name the two geometrical figures with two axes of symmetry.
9. What should be the width of every column in the graph?

Q I B Solve any four of the following **(8)**

1. Define Concurrent lines with figure.
2. Write the numbers in the following examples using the proper signs:
   a) Temperature of Goa is 10^0c above 0^0.
   b) A kite is flying at a distance of 120 metres from the ground.
3. Add : $6\frac{1}{3} + 2\frac{1}{3}$
4.. Multiply : 62.32□2.5
5. Information about the Temperature in degree Celsius in different cities on a certain day is given below.Answer the following questions from the data.

Name of the cities	Chandrapur	Pune	Panchgani	Nashi	
Temperature	35^0c	30^0c	25^0c	30^0c	

a) Which city had the highest temperature?
b) Which cities had a maximum temperature of 30^0c ?

Q.II A Choose the correct alternative from the following and rewrite the sentence. **(8)**

1. The lineAB is written as _____.
   a) Seg AB b) Ray AB c) Line AB d) None of these
2. ____ rays having a common vertex which do not form a line, form an angle..
   a) one b) two c) three d) four
3. Zero is always _____ than a positive integer.
   a) bigger b) more c) smaller d) none of these
4. $7\frac{2}{5}$.= _____
   a) $\frac{19}{5}$ b) $\frac{37}{5}$ c) $\frac{30}{5}$ d) $\frac{32}{5}$
5. The H.C.F of 81 and 99 is ____.
   a) 3 b) 81 c) 11 d) 9
6. If $\frac{x}{2}$=1 then x= _____
   a) 2 b) 4 c) -2 d) 6
7. If S.P=4090 and C.P= 4100,then loss= _____
   a) 10 b) 20 c) 90 d) 5
8. In a ratio if the denominator is ____ then it is called a percentage
   a) 10 b) 100 c) 1000 d) 10000

QII B Solve Any four of the following **(8)**

1. Anita was driving at a speed of 85.6km per hour. The road had a speed limit of 55km per hour. By how much should she reduce her speed to be within the speed limit?
2. Draw an angle of 105^0 using a Protractor.
3.

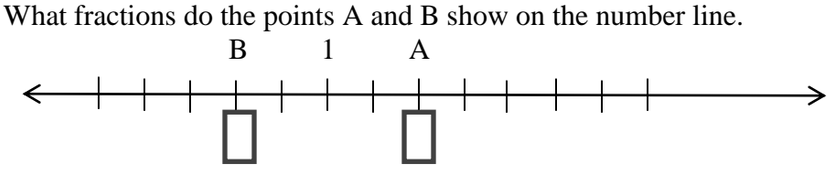

What fractions do the points A and B show on the number line.

0

4. The table below shows the rainfall received by Wadgaon in the year 2006. Draw the corresponding bar graph. (Scale on Y-axis 1cm=2cm rainfall.

Month	June	July	August	September
Rainfall(cm)	5	20	15	10

5. Complete the number of axes of Symmetry in the given table

Geometrical shape	Number of Axes of Symmetry
Circle	
Right Angled Triangle	
Parallelogram	
Kite	

Q III A Solve Any four of the following **(8)**

1. Construct an angle bisector to obtain an angle of $60^{0.}$
2. Complete the table

-	-4	+7
-3		
8		

3. Aradhana grows potatoes in $\frac{2}{5}$ part of her garden, green peas in $\frac{1}{3}$ part and brinjals in the remaining part.On how much of her plot did she plant brinjals.
4. A pharmaceutical manufacturer bought 0.25quintal of hirada,a medicinal plant for 9500rupees.What is the cost per quintal of hirada?
5. Rewrite the following using a letter "b"
   a) Six times a number is 60. (b)Dividing a number by 8 gives 2.

Q.III B. Solve any four of the following. **(8)**

1. Give two examples of each of the following
   a) Numbers divisible by 3 and 9. b) Numbers divisible by 2 and 4.
2. Say whether a triangle with sides 8.4cm, 16.4cm and 4.9cm can be drawn.
   Give the reason for your answer.
3. Find the L.C.M of 24 and 36.
4. Solve the equation: a) m - 5 =-12 b) y + 5=1
5. What would be the interest for one year on rupees 6000 at a rate of 10 p.c.p.a?

Q.IV. Solve any six of the following **(18)**

1. Use the divisibility tests to determine whether the following numbers are divisible by 2,3,4,,5,9.

   999 1215 171 1990 460 555
2. Haraba owns some sheep. After selling 34 of them in the market , he still has 176 sheep. How many sheep did Haraba have at first ?
3. If 14 chairs cost Rs. 5992, how much willhave to be paid for 12 chairs ?
4. A certain organization adopted 18**%** of 400 schools in a district. How many schools did it adopt ?
5. Harbha singh bought 500kg of rice for Rs. 22000 and sold it all at a rate of Rs. 48 per kg. How much profit did he make ?
6. Ahmed chacha borrowed Rs.25000 at 12 p.c.p.a for a year. What amount will he have to return to the bank at the end of the year ?
7. The lengths of the sides of the triangles are given, Say what types of triangles they are.
   a) 3cm, 4cm, 5cm
   b) 3.4cm, 3.4cm, 5cm
   c) 4.3cm, 4.3cm, 4.3cm

Q.V. Solve any two of the following **(8)**

1. Ravina has some pearls. She wants to make necklaces with equal number of pearls in each.If she makes necklaces of 40,50 and60 pearls,there is no pearl left over.What is the least number of beads she must have ?
2. Kundanlal bought 120 cookers at Rs. 800 each. He paid Rs. 1600 for transpottation.If he wants to make a profit of Rs. 20000. What should be the selling price of each cooker?
3. Abbas bought a box of 60apples for Rs. 400 and sold them all at the rate of Rs. 10each.Did he make a profit or incur a loss?What was its percentage?

Q.VI Solve any two of the following **(6)**

1. At a sugar factory 5376kg of sugar can be obtained from 48 tonnes of sugarcane. If Savitatai has grown 50 tonnes of sugarcane, how much will it yield?
2. In the election 1080 of the 1200 women in Jambhulgaon seen cast their vote while 1360 of the 1700 in Wadgaon cast theirs. In which village did a greater proportion of women cast their votes ?
3. Lalitabai sowed seeds worth Rs. 13700 in her field. She had to spend Rs. 5300 on fertilizers and spraying pesticides and Rs. 7160 on labour. If on selling her produce she earned Rs.35400. What was her profit or her loss ?

ठाकुर वद्या मंदिर हाईस्कूल एवं जूनियर **कॉलेज**

कक्षा- छठी द्वितीय सत्र **पुनर**परीक्षा **2018-19** अंक- **100**

दिनांक- **/02/2019** वषय-हिंदी समय **-3** घंटे

(गद्य वभाग**)**

प्रश्न १ निम्न ल खत परिच्छेद को पढ़कर दी गई सूचना के अनुसार कृतियाँ कीजिएः

लोहा ः तू राजाओं धनिकों का प्यारा है मैं कसानों मजदूरों का प्यारा हूँ। गरीबों की सेवा करने में मुझे सुख मलता है। राजाओं के दिन लद गए अब तो श्र मकों के दिन हैं।

सोना ः मुझसे तो मेहनत नहीं होती। मै तो आराम से रहता आया हूँ और आराम से रहना चाहूँगा।

लोहा ः आराम हराम है। श्रम में ही जीवन की सफलता है तुमने देखा है मैं कतना काम करता हूँ। मैं कल कारखानों में दिन **-** रात काम करता हूँ। जो काम करेंगे उन्हीं का सम्मान होगा।

सोना ः तो मेरा अब क्या होगा दादा मुझे घबराहट हो रही है।

1 आकृति पूर्ण कीजिए:- 02

i) सोने की गर्व से युक्त बातें [ ] [ ]

ii) लोहा प्यारा है [ ] [ ]

2 सही कम में ल खए- 02

i-जो काम करेंगे उन्हीं का सम्मान होगा ।

ii-कल कारखानों में दिन रात काम करता हूँ ।

iii-मुझे घबराहट हो रही है ।

iv-राजाओं के दिल लद गए हैं ।

3 1) परिच्छेद से दो संज्ञा शब्द ल खए । 02

i ---------- ii ----------

2) परिच्छेद से दो उपसर्गयुक्त शब्द ल खए । 01

i ---------- ii ----------

4 'सोने की उपयो गता' इस वषय पर अपने वचार 5-6 पंक्तियों में लि खए। 02

प्र .१(आ) पठित परिच्छेद पढ़कर दी गई सूचना के अनुसार कृतियाँ कीजिए:-

तभी एक चमत्कार हो गया। अचानक बिजली आ गई। कूलर-पंखे चलने लगे। कमरा बिजली की रोशनी से जगमगा उठा। सभी बच्चे ख़ुशी से चल्ला उठे।

मगर बिजली आने भर से तो प्यास बुझनेवाली नहीं थी। अंकल को भी अचानक कुछ याद हो आया। वे ख़ुशी से बोल उठे,"अरे बच्चों,मैं तो भूल ही गया था क बड़ेवाले पानी के कूलर में पानी भरा हुआ है ।"

अगले ही पल वहाँ का दृश्य बदल गया। कमरा ठंडी हवा से भर उठा। बच्चे-बड़े सब ठंडे पानी के साथ चटपटे भोजन का स्वाद लेने लगे। बबलू की तो बाँछे खल उठी।

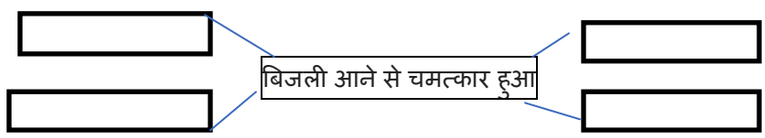

1 आकृति पूर्ण कीजिए- 02

2 एक शब्द में उत्तर ल खए- 02

i-प्यास कससे नहीं बुझेगी-

ii-अचानक कसे कुछ याद हो आया-

iii-कमरा भर गया-

iv-बच्चे कैसे भोजन का स्वाद लेने लगे-

3 (1)- वलोम शब्द ल खए- 01

i-दुखी× ---------- ii-पानी× ----------

(2)-परिच्छेद से दो वदेशज शब्द ल खए- 01

i) - ---------- ii - ----------

4 बिजली की क्या उपयो गता है? इस वषय पर अपने वचार 5-6वाक्यों में ल खए। 02

(इ) निम्न ल खत अपठित परिच्छेद को पढ़कर सूचना के अनुसार कृतियां कीजिए ।

वृक्ष प्रकृति की अनुपम देन है।ये पृथ्वी और मनुष्य के लए वरदान हैं। कसी क्षेत्र वशेष में अनेक वृक्षों का समूह वन कहलाता है।वन हमारे लए ईश्वर की सबसे बड़ी भेंट हैं। ये पृथ्वी और देश की सुंदरता बढ़ाते हैं।ये देश की सुरक्षा और समृ द्ध में भी सहायक होते हैं।वनों से मलनेवाले लाभ अब समाप्त हो रहे हैं।वनों से मलनेवाली इमारती लकड़ी लाख,रबर,गोंद आदि भी कम हो गए हैं।वनों के अभाव में कई लोगों की रोजी-रोटी भी समाप्त हो गई है।अतः अ धक से अ धक पेड़ लगाकर पर्यावरण को सुर क्षत कर जीवन को खुशहाल बनाने की आवश्यकता है।

प्र .(1) आकृति पूर्ण कीजिए- 02

i) वन सहायक होते हैं

ii वनों के अभाव मे समाप्त हो गया है

2)

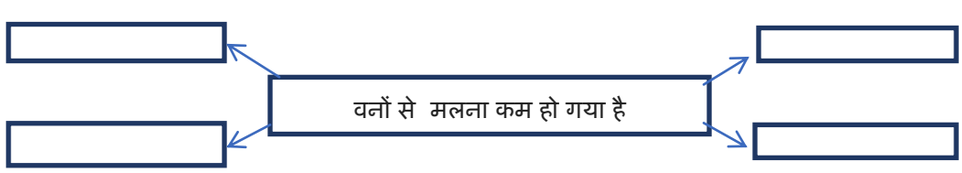

1 संजाल पूर्ण कीजिए:- 02

3 i) पर्यायवाची शब्द ल खए- 01

i- मनुष्य- ---------- ii- क्षेत्र- ----------

2.परिच्छेद से दो प्रत्ययवाले शब्द ल खए- 01

i) - ---------- ii) - ----------

4 वृक्षो का हमारे जीवन में क्या उपयो गता है?इस वषय पर अपने वचार 5-6 पंक्तियों में ल खए। 02

(पद्य वभाग)

प्र.2 अ निम्न ल खत परिच्छेद को पढ़कर सूचना के अनुसार कृतियाँ कीजिए ।

धूप-छाँव जीवन का हिस्सा,
कभी उजाला,कभी अँधेरा
रात हो चाहे जितनी लंबी,
उसका भी है अंत सवेरा।
समय एक सा कभी न रहता,
थोड़ा धीरज धरना जी,
तूफाँ तो आते रहते हैं,
इनसे भी क्या डराना जी।

1 आकृति पूर्ण कीजिए:- 02

i) जीवन का हिस्सा है **:** 1) 2)

i) जीवन में होता है**:** **1)** **2)**

2 निम्न ल खत जो ड़याँ मलाइए- 02

१) धूप-छाँव	अंत सवेरा
२) रात हो चाहे	आते रहते हैं
३) तूफाँ तो	जीवन का हिस्सा
४) उसका भी है	जितनी लंबी

3 उपर्युक्त पंक्तियों का भावार्थ ल खए । 02

(आ) निम्न ल खत मुद्दों के आधार पर कसी एक क वता का काव्य वश्लेषण कीजिए ।

1-नदी कंधे पर 2-सोयी मेरी छौना रे □

1-क व का नाम 01
2-क वता की वधा 01
3-पसंद की पंक्तियाँ 01
4-पंक्तियाँ पसंद होने के कारण 01
5-क वता से प्राप्त संदेश 02

(इ) अपठित पद्यांश पढ़कर सूचना के अनुसार कृतियाँ कीजिए-

यह भारत वर्ष हमारा है,
हमको प्राणों से प्यारा है
है यहाँ हिमालय खड़ा हुआ,
संतरी सरीखा अड़ा हुआ,
गंगा की निर्मल धारा है,
यह भारत वर्ष हमारा है।
जन्मे थे यहीं राम-सीता,
गुंजी थी यहीं मधुर गीता,
तन-मन-धन प्राण चढ़ाएंगे,
हम इसका मान बढ़ाएंगे
जग का सौभाग्य सतारा है,
यह भारत वर्ष हमारा है।

1 संजाल पूर्ण कीजिए:- 02

देशभक्त चढ़ाना चाहता है

2 आकृति पूर्ण कीजिए:- 02

i- पद्यांश में आए पति-पत्नी का नाम- (--------- □ ---------)

ii- जग का सौभाग्य है- (---------)

iii- कवि मान बढ़ाएगा- (---------)

3 अंतिम पाँच पंक्तियों का सरल अर्थ ल खए। 02

(पूरक पठन)

प्र.3 (अ) निम्न ल खत परिच्छेद को पढ़कर सूचना के अनुसार कृतियाँ कीजिए।

शहर में आनंद महोत्सव का आयोजन कया गया था। जिसमें व भन्न राज्यों की संस्कृति एवं शल्पकला की तथा अन्य दुकानें सजी हुई थीं। इनमें व वध कलाओं की वशेषताओं के दर्शन,खेल,प्रदर्शनी,मौत का कुआँ, छोटे-बड़े झूले,कठपुतली का नृत्य और खाने-पीने की दुकानें आक र्षत कर रही थीं। प्रीती अपने मत्र तेजस,प्रसन्ना और मृण्मयी के साथ महोत्सव देखने आई थी।

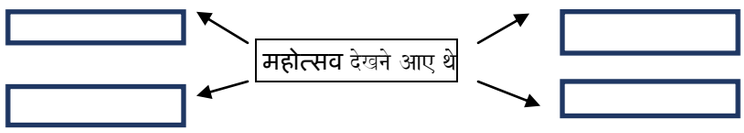

1 संजाल पूर्ण कीजिए- 02

2 अंध श्रद्धा को आप कैसे दूर करोगे? इस वषय पर 5-6पंक्तियों में अपने वचार ल खए। 02

(आ) पठित पद्यांश पढ़कर सूचना के अनुसार कृतियाँ कीजिए।

जागे,खेले,रूठे तू,
हँस-हँस के मनाऊँ मैं।
खलौनों की दुनिया की
सैर तुझे कराऊँ मैं।
मेरी प्यारी सलोनी रे!
सोई मेरी छौना रे!

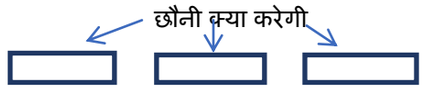

1 आकृति पूर्ण कीजिए:- 02

i) छौनी क्या करेगी

ii) बच्ची कैसी है .

2 उत्तर ल खए:- 02

माँ करना चाहती है-

i-

ii-

(व्याकरण वभाग)

प्र.4 (क) सूचना के अनुसार कृतियाँ कीजिए:-

1 (क) रेखां कत शब्द को पहचानकर उसके भेद ल खए :- 01

i) बाहर भीड़ क्यों लगी है?

(ख)-निम्न ल खत शब्द का प्रयोग करके वाक्य बनाइए :- 01

(i)-आधार

01

2 (i)-निम्न ल खत वाक्य में प्रयुक्त अव्यय ढूंढकर उसका भेद ल खए:-

आज बहुत गरमी है। 01

(ii)-निम्न ल खत अव्यय का अपने वाक्य में प्रयोग कीजिए:-

लेकिन

3 काल पहचान कर उसके भेद ल खए:- 02

i-मैं अपने परिवार के साथ घूमने गया ।

ii-वह सभी को पढा रहा है।

4 ता लका पूर्ण कीजिए:- 02

सं ध	सं ध वच्छेद	भेद
महौषधि	----------	वृ द्ध सं ध
--------	सूर्य+उदय	गुण सं ध

5 निम्न ल खत वाक्य का वाक्य भेद ल खए:- 02

i-मेरा मत्र कल्याण में रहता है।

ii-तुम पढ़ाई करो और हम सब सफाई करेगें।

6 निम्न ल खत मुहावरे का अर्थ लखकर अपने वाक्यों में प्रयोग कीजिए:- 01

i) ऑखे दिखाना

(ii)-अधोरेखां कत वाक्यांश के लए उ चत मुहावरों का चयन कर वाक्य फर से ल खए:- 01

(धमा-चौकड़ी मचाना, धुँआ कर देना)

वद्यालय के वा षकोत्सव में सभी बच्चे धूम मचा रहे थे।

7 वाक्य शुद्ध करके फर से ल खए:- 02

(i)-बच्चे शोर मचा रहा है ।

(ii)-तुम सांत हो जाओ ।

8 सहायक क्रयाएँ पहचानकर ल खए:- 01

(i)-रोहन खेलने नहीं आ रहा है ।

(ii)-यात्रियों को समय पर स्टेशन पहुँचना होगा ।

9 प्रथम और द् वतीय प्रेरणार्थक रूप ल खए:- 01

क्रया	प्रथम प्रेरणार्थक	द् वतीय प्रेरणार्थक
पढ़ना	.....	..... .

10 वाक्य में यथास्थान वराम चह्नों का प्रयोग कीजिए:- 01

जो पढ़ाई करेंगे उन्हीं को अच्छे अंक मलेंगे

11 वाक्य में प्रयुक्त कारक पहचानकर उसके भेद ल खए:- 01

पेड़ में फल लगे हैं।

(रचना वभाग)

प्र.5.अ **1)** पत्र लेखन : 05

प्रज्ञा / प्रांशु पटेल ६६,जे.वी.मार्ग,चंदन हॉस्टल,मुलुंड,पूर्व,से अपने पताजी ७०६,नालंदा सोसाइटी,पवई,मुंबई, को अपनी द् वतीय सत्र परीक्षा की तैयारी के बारे में बताते हुए पत्र लखता / लखती है।

अथवा

हंसराज/हं सका गड़ा,१३०२,भू म टॉवर, सांताक्रूज पूर्व ,से अपने भाई का दाखिला के लए,प्रधानाचार्य,स्वामी दयानंद वदयालय,सांताक्रूज पूर्व,को पत्र लखता / लखती है।

05

2)

निम्न ल खत परिच्छेद को पढ़कर ऐसे पाँच प्रश्न बनाइए जिनके उत्तर एक वाक्य में हों-

मुंबई महाराष्ट्र राज्य की राजधानी है। मुंबई की गनती भारत के बड़े शहरों में होती है। मुंबई शहर अरब सागर के कनारे बसा है। यह व्यापार का बहुत बड़ा केंद्र है। मुंबई को देश की आ र्थक राजधानी कहा जाता है। यहाँ बहुत सारे दफ्तर,बैंक, सनेमाघर और होटल है।रानीबाग यहाँ का प्र सद्ध च ड़ायाघर है। यहाँ का म्यूजियम भी देखने लायक है। मुंबई एक पंचरंगी शहर है। इसे 'छोटा भारत' भी कहते है।

आ. (1) वृत्तांत लेखन- 05

वद्यालय में मनाए गए बाल दिवस समारोह का लगभग 60 से 80 शब्दों में वृत्तांत लेखन कीजिए।

(वृत्तांत में स्थल,काल,घटना का होना अनिवार्य है।)

(2) वज्ञापन लेखन- 05

कसी घड़ी कंपनी के लए वज्ञापन तैयार कीजिए। मोबाइल की गुणवत्ता ,लाभ,मूल्य का भी उल्लेख कीजिए।

(3) निम्नलिखित मुद्दों के आधार पर ७०-८० शब्दों में कहानी लेखन कीजिए- 05

एक नाई- मुर्गी खरीदना-सोने का अंडे देने वाली मुर्गी- अंडे पाकर अमीर बनना-सभी अंडे एक साथ पाने की लालच-मुर्गी का पेट चीरना-एक भी अंडा न पाना -सीख।

(इ) निबंध लेखन- 07

निम्न ल खत वषयों में से कसी एक वषय पर लगभग ८० से १०० शब्दों में निबंध ल खए।

(1)-मकर संक्रांति (2)-परिश्रम का महत्व

शुभ कामनाओं सहित।

(व्याकरण वभाग)

प्र.4-सूचना के अनुसार कृतियाँ कीजिए:- (1)(क)- रेखां कत शब्द को पहचानकर उसके भेद ल खए :- (१)

i-बाहर भीड़ क्यों लगी है?

(ख)-निम्न ल खत शब्द का प्रयोग करके वाक्य बनाइए।

(१)

(i)-आवश्यकता

2-(i)-निम्न ल खत वाक्य में प्रयुक्त अव्यय ढूंढकर उसका भेद ल खए:-

(१)

वाह! कतना सुंदर दृश्य है।

02

(ii)-निम्न ल खत अव्यय का अपने वाक्य में प्रयोग कीजिये:- (१)

परंतु

3-काल पहचान कर उसके भेद ल खए:-

(१)

i-मैं अपने परिवार के साथ घूमने गया था।

ii-वह सभी को दान देता है।

4-ता लका पूर्ण कीजिए:- (२)

सं ध	सं ध वच्छेद	भेद
सदैव	----------	वृ द्ध सं ध
--------	महा+उदय	गुण सं ध

5-निम्न ल खत वाक्य का वाक्य भेद ल खए:- (१)

i-मेरा मत्र कल्याण में रहता है।

ii-तुम पढ़ाई करो और हम सब सफाई करेगें।

(6)(i)-निम्न ल खत मुहावरे का अर्थ लखकर अपने वाक्यों में प्रयोग कीजिये:- (१)

चंपत होना

(ii)-अधोरेखां कत वाक्यांश के लए उ चत मुहावरों का चयन कर वाक्य फर से ल खए:-

(१)

(धमा-चौकड़ी मचाना, धुँआ कर देना)

वद्यालय के वा र्षकोत्सव में सभी बच्चे धूम मचा रहे थे।

(7)-वाक्य शुद्ध करके फर से ल खए:- (२)

(i)-एक दीन मैं पड़ रहा था।

(ii)-कल तुम पढ़ रहे हो।

(8)-सहायक क्रयाएँ पहचानकर ल खए:-(१)

(i)-रोहन खेलने नहीं जा सका।

(ii)-यात्रियों को समय पर स्टेशन पहुँचना चाहिए।

(9)-प्रथम और द् वतीय प्रेरणार्थक रूप ल खए:- (१) क्रया प्रथम प्रेरणार्थक द् वतीय प्रेरणार्थक

सोना .... (10)- वाक्य में यथास्थान वराम चह्नों का प्रयोग कीजिए:-

(१)

जो पढ़ाई करेंगे उन्हीं को अच्छे अंक मलेंगे

(11)-वाक्य में प्रयुक्त कारक पहचानकर उसके भेद ल खए:- (१)

पेड़ से फल गरते हैं।

(रचना वभाग)

प्र.5.अ-(1)- पत्र लेखन (५)

प्रज्ञा / प्रांशु पटेल ६६,जे.वी.मार्ग,चंदन हॉस्टल,मुलुंड,पूर्व,से अपने पताजी ७०६,नालंदा सोसाइटी,पवई,मुंबई, को अपनी द् वतीय सत्र परीक्षा की तैयारी के बारे में बताते हुए पत्र लखता / लखती है।

अथवा

हंसराज/हं सका गड़ा,१३०२,भू म टॉवर, सांताक्रूज पूर्व ,से अपनी बहन की फीस माफ़ी के लए,प्रधानाचार्य,स्वामी दयानंद वदयालय,सांताक्रूज पूर्व,को पत्र लखता / लखती है।

(2):-निम्न ल खत परिच्छेद को पढ़कर ऐसे पाँच प्रश्न बनाइए जिनके उत्तर एक वाक्य में हों-

(५)

मुंबई महाराष्ट्र राज्य की राजधानी है।मुंबई की गनती भारत के बड़े शहरों में होती है। मुंबई शहर अरब सागर के कनारे बसा है। यह व्यापार का बहुत बड़ा केंद्र है।मुंबई को देश की आ र्थक राजधानी कहा जाता है।यहाँ बहुत सारे दफ्तर,बैंक, सनेमाघर और होटल है।रानीबाग यहाँ का प्र सद्ध च ड़याघर है।यहाँ का म्यूजियम भी देखने लायक है।मुंबई एक पंचरंगी शहर है।इसे 'छोटा भारत'भी कहते है।

आ.(1)-वृत्तांत लेखन- (५)

वद्यालय में मनाए गए बालदिवस समारोह का लगभग 60 से 80 शब्दों में वृत्तांत लेखन कीजिए।

(वृत्तांत में स्थल,काल,घटना का होना अनिवार्य है।)

(2)- वज्ञापन लेखन- (५)

कसी मोबाइल कंपनी के लए वज्ञापन तैयार कीजिए।मोबाइल की गुणवत्ता ,लाभ,मूल्य का भी उल्लेख कीजिए।

(3)-कहानी लेखन- (५)

एक नाई- मुर्गी खरीदना-सोने का अंडे देने वाली मुर्गी- अंडे पाकर अमीर बनना-सभी अंडे एक साथ पाने की लालच-मुर्गी का पेट चीरना-एक भी अंडा न पाना -सीख।

(इ)-निबंध लेखन- (५)

निम्न ल खत वषयों में से कसी एक वषय पर लगभग ८० से १०० शब्दों में निबंध ल खए। (७)

(1)-मेरा प्रय पक्षी (2)-होली

शुभ कामनाओं सहित।